Name _____

Everyday Math for 2nd Grade
Home Link Companion 8.4

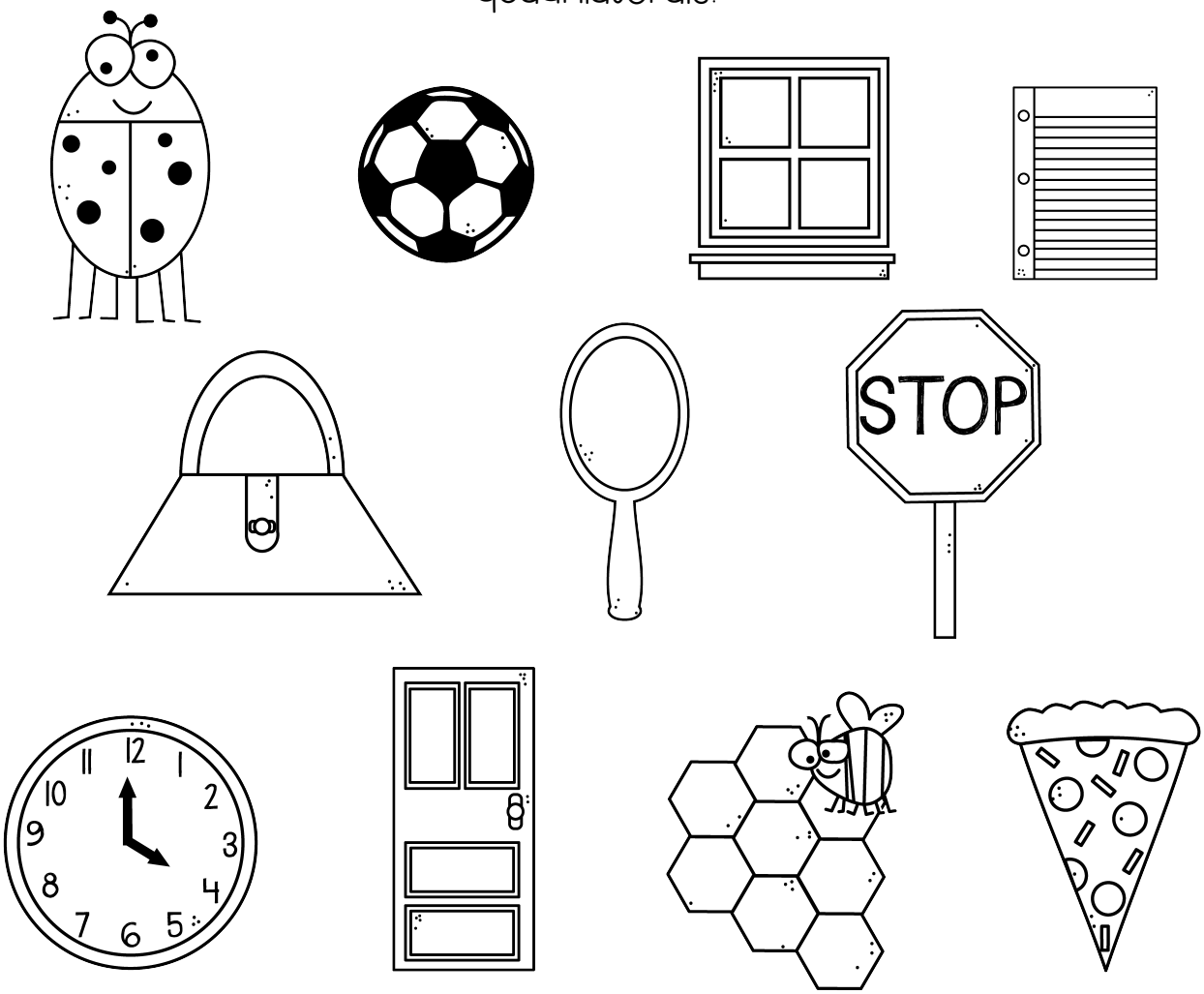

Circle the quadrilaterals and put an X on the shapes that are not quadrilaterals.

Draw 3 quadrilateral shapes.

@ourstrangeclass